Name _____ Date _____

Mr. Schlansky Geometry

# *Constructions Review Sheet*

1.

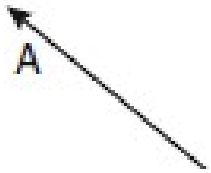

Using a compass and straightedge, construct the angle bisector of $\angle ABC$ shown below. [Leave all construction marks.]

2.

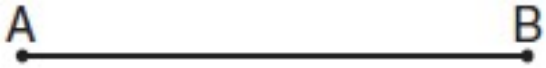

Using a compass and straightedge, and $\overline{AB}$ below, construct an equilateral triangle with all sides congruent to $\overline{AB}$. [Leave all construction marks.]

3.

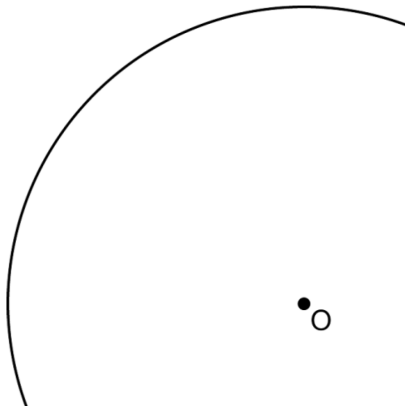

Using a straightedge and compass, construct a hexagon inscribed in circle *O* below. [Leave all construction marks.]

4.

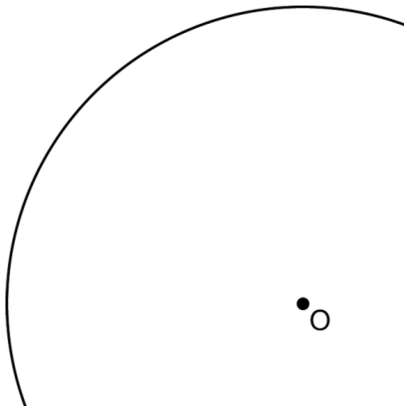

Using a straightedge and compass, construct a square inscribed in circle *O* below. [Leave all construction marks.]

5.

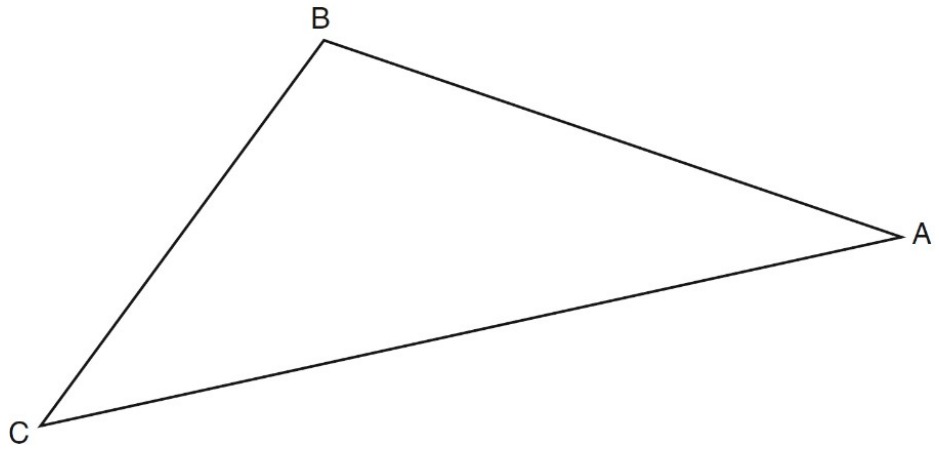

Using a compass and straightedge, construct a median to side AB. [Leave all construction marks.]

6.

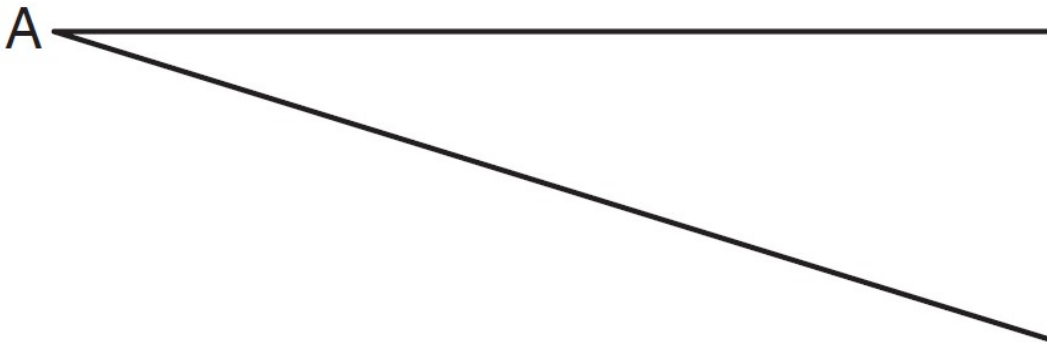

On the diagram of $\triangle ABC$ shown below, use a compass and straightedge to construct an altitude from B to side $\overline{AC}$. [Leave all construction marks.]

7.

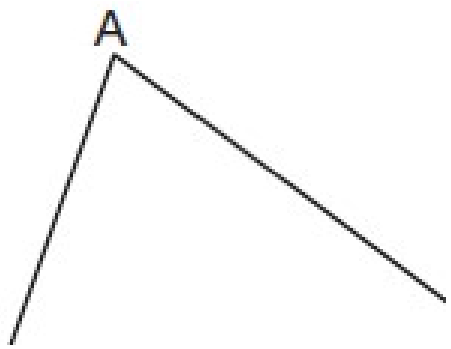

Triangle *ABC* is shown below. Using a compass and straightedge, construct the dilation of $\triangle ABC$ centered at *B* with a scale factor of 2. [Leave all construction marks.]

8.

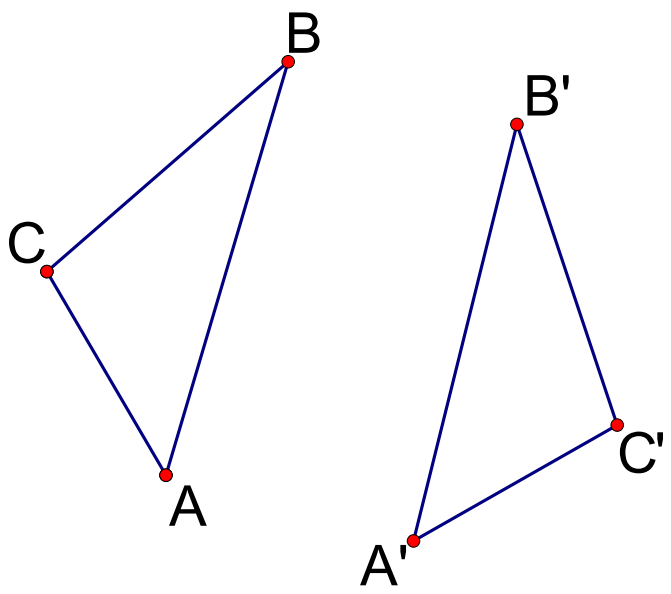

Construct the line of reflection for the following: